Name: _____

Monkey Frames

Draw dots in the ten frames to help you answer the addition questions.

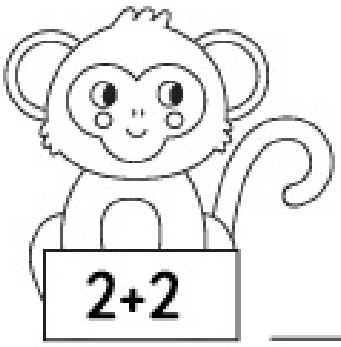

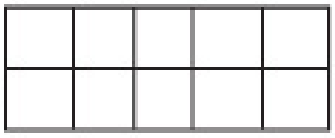

____+____ = ____

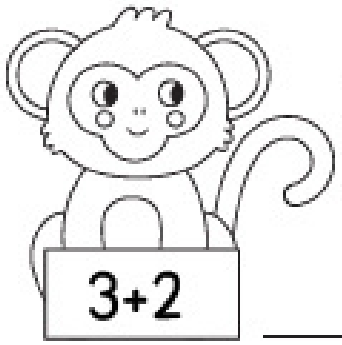

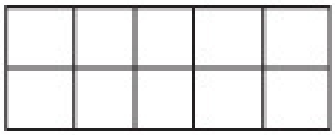

____+____ = ____

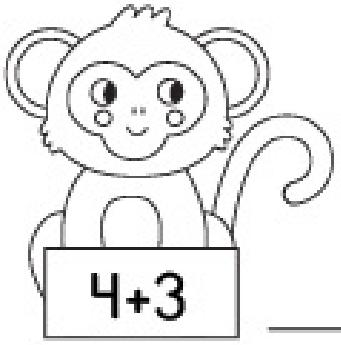

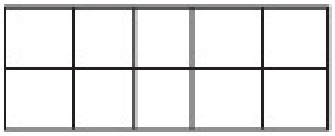

____+____ = ____

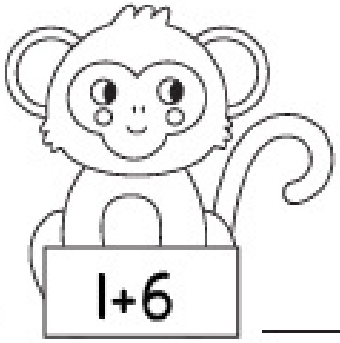

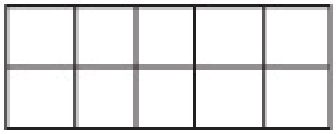

____+____ = ____

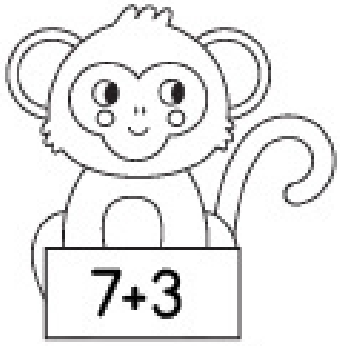

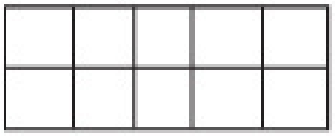

____+____ = ____

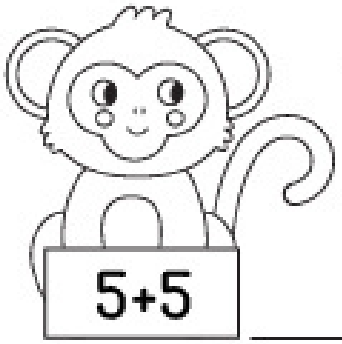

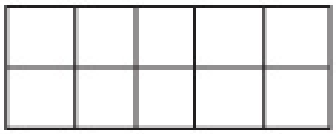

____+____ = ____